Foundation Stage Home learning

Manor Court Community Primary School

Sheet 1

0 1 2 3 4 5

6 7 8 9 10

Can you practise independently. How far can you count?

Sheet 2

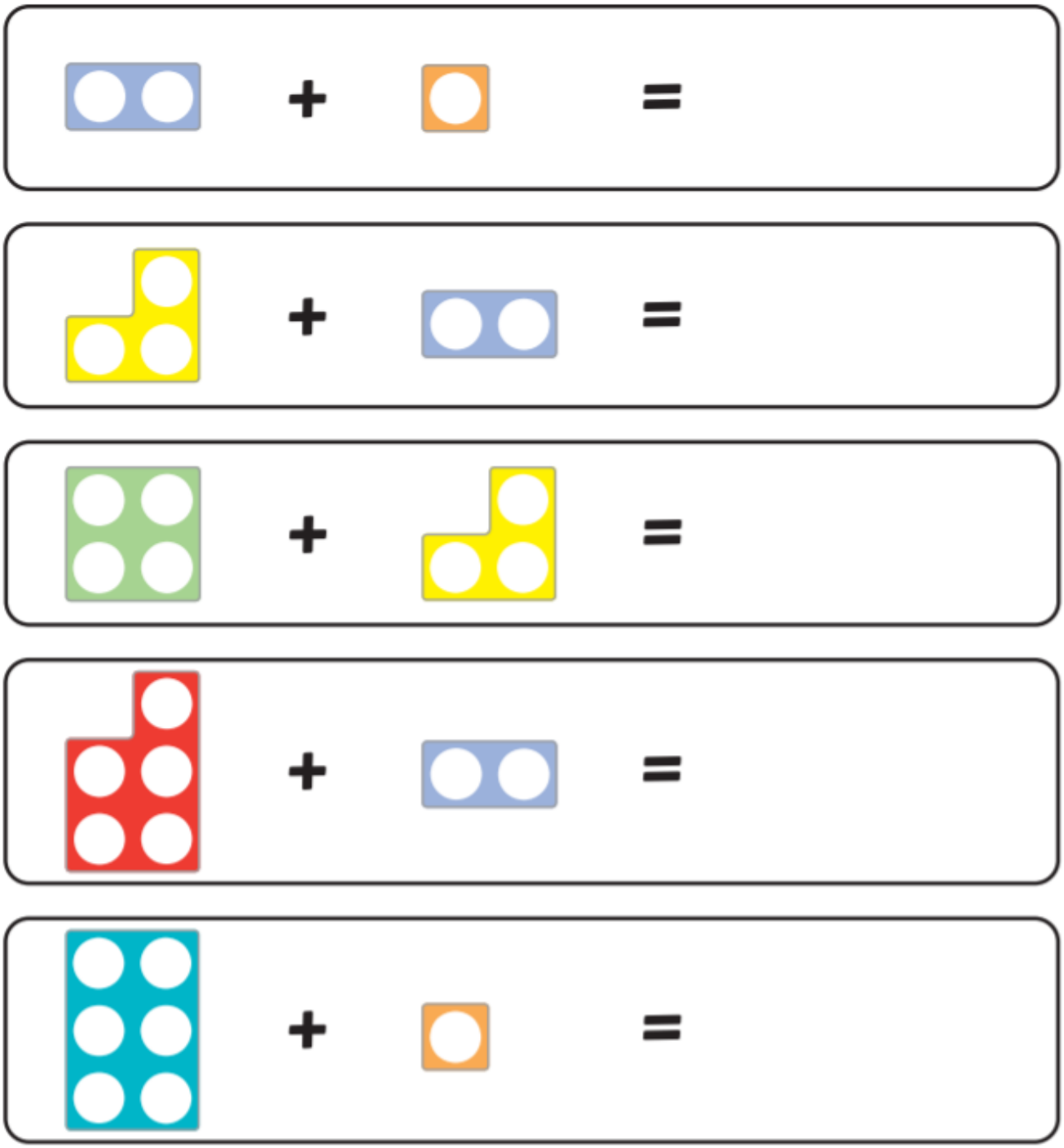

Sheet 3

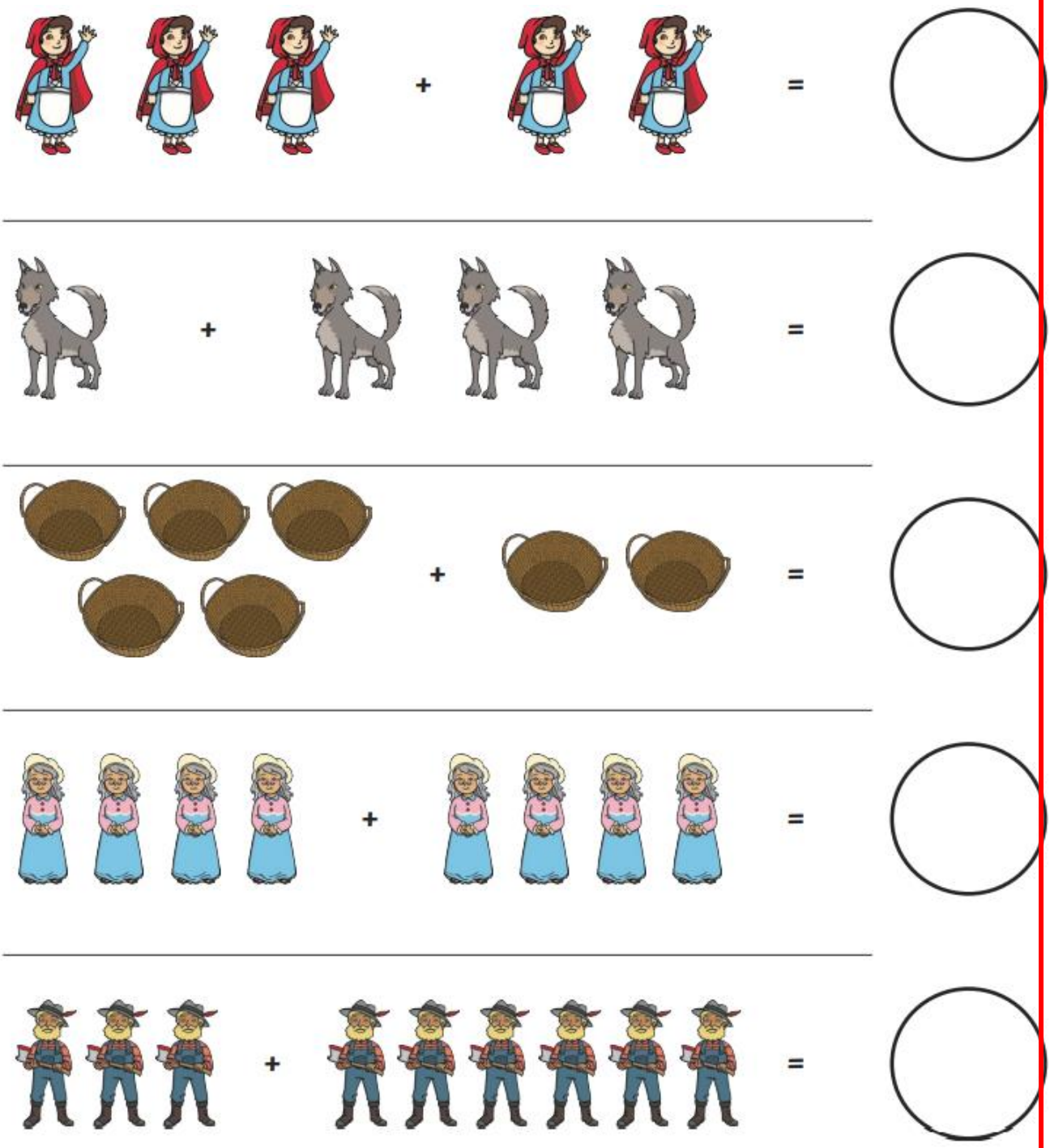

Can you sound out each word and add the correct letters?

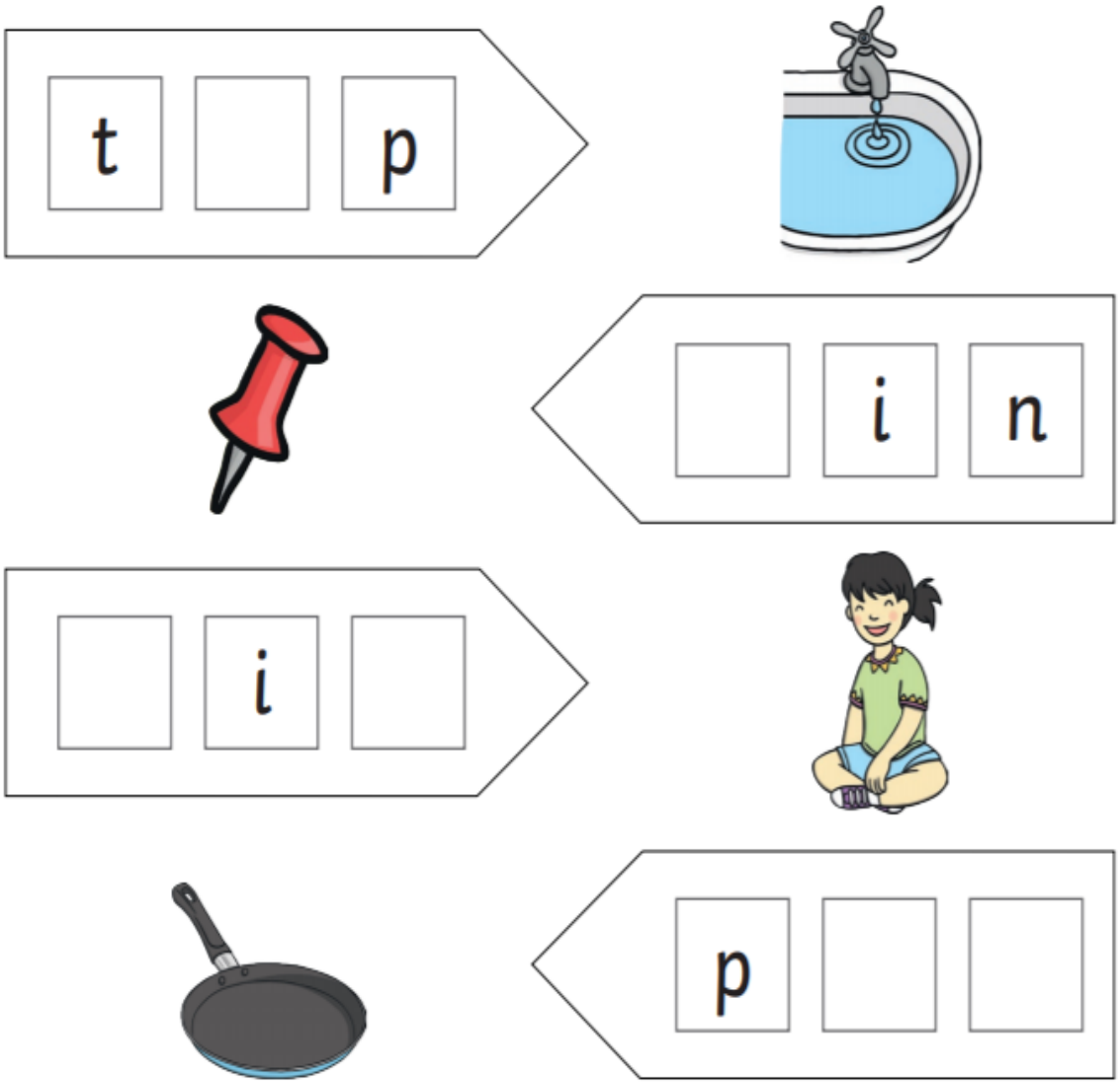

Sheet 5

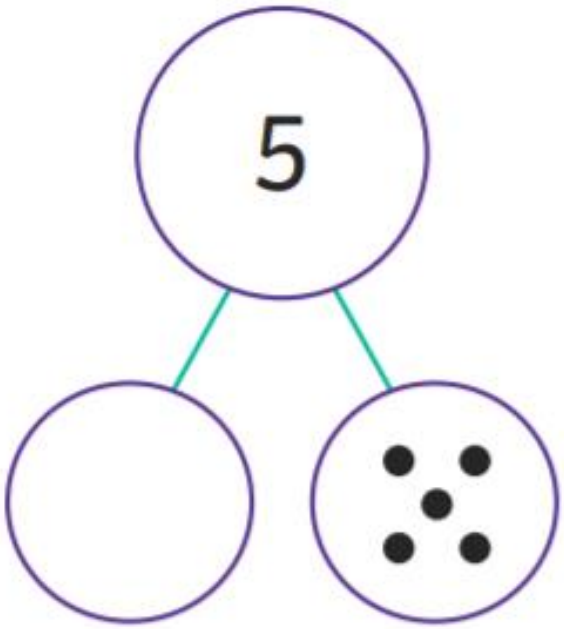
5

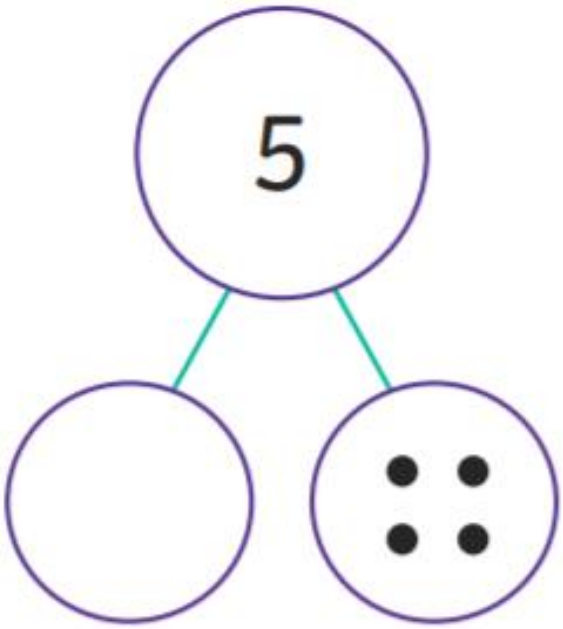
5

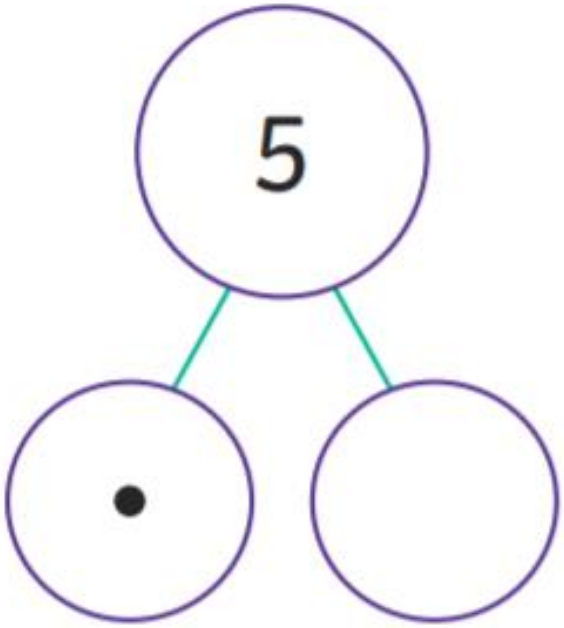
5

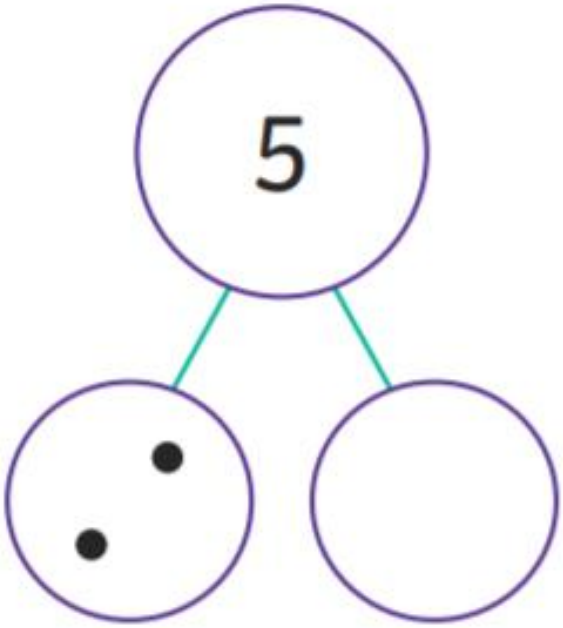
5

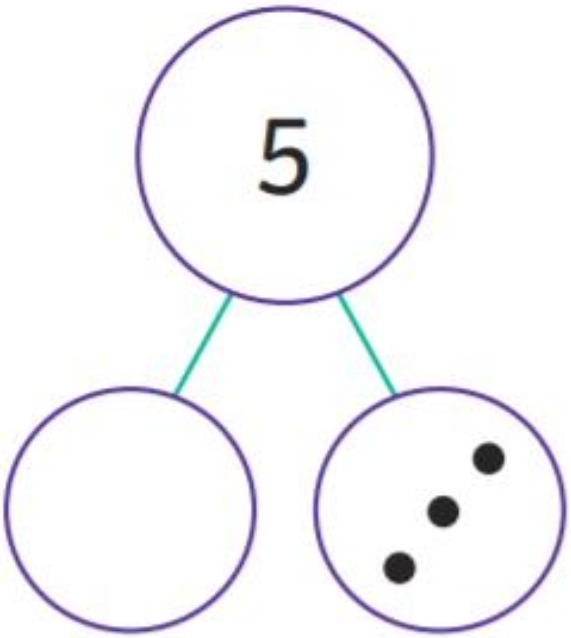
5

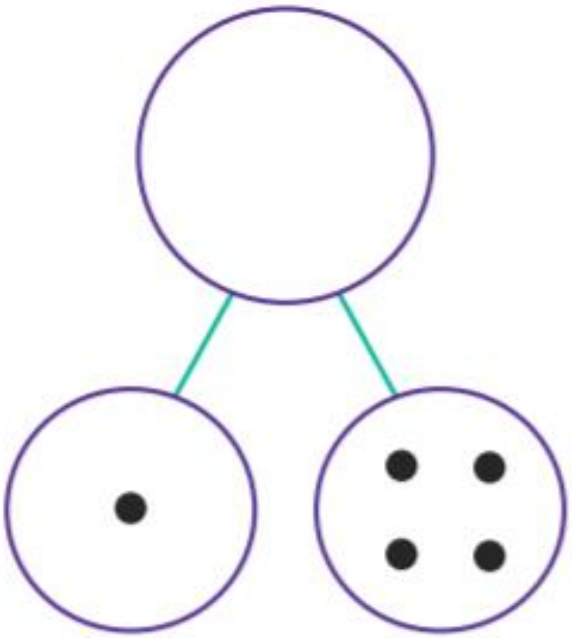

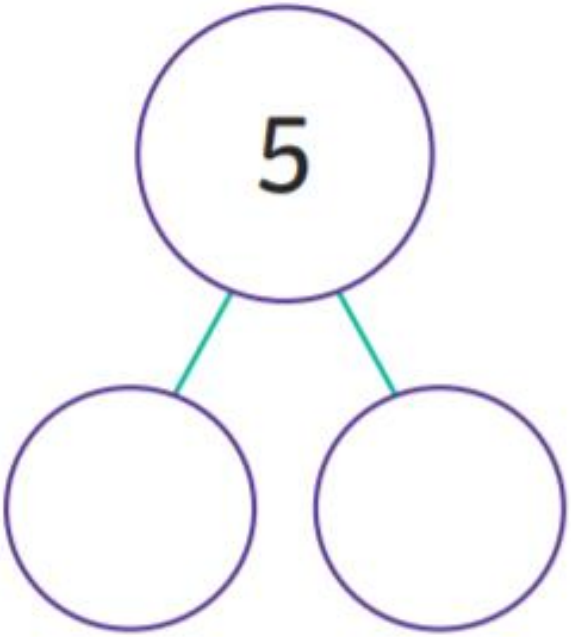
5

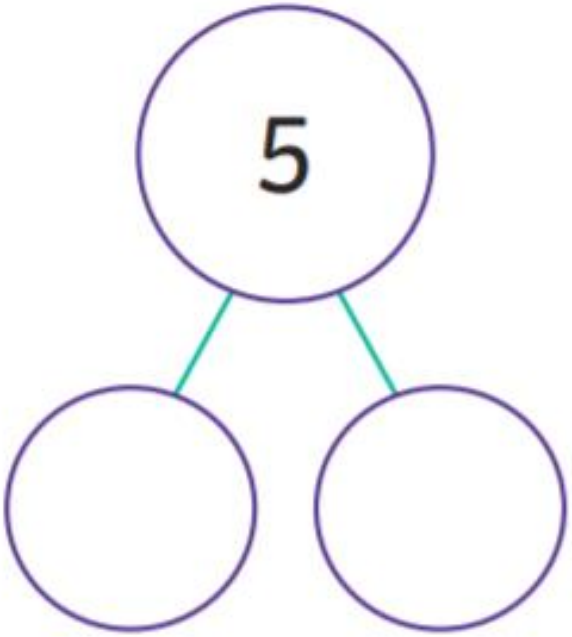
5

Sheet 6

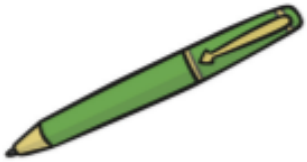

_____

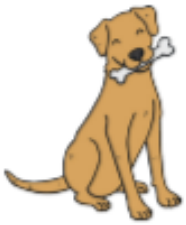

_____

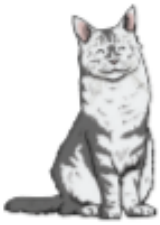

_____

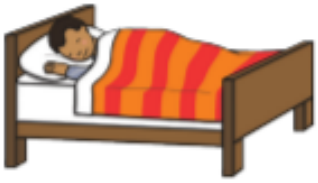

_____

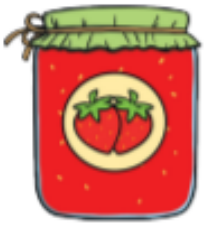

_____

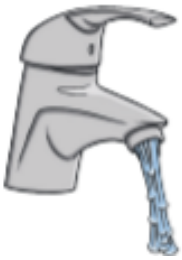

_____

Sheet 7

Please practice writing these tricky words

The he she was love some

Come all you your said

Sheet 8

What Can You See in the Garden?

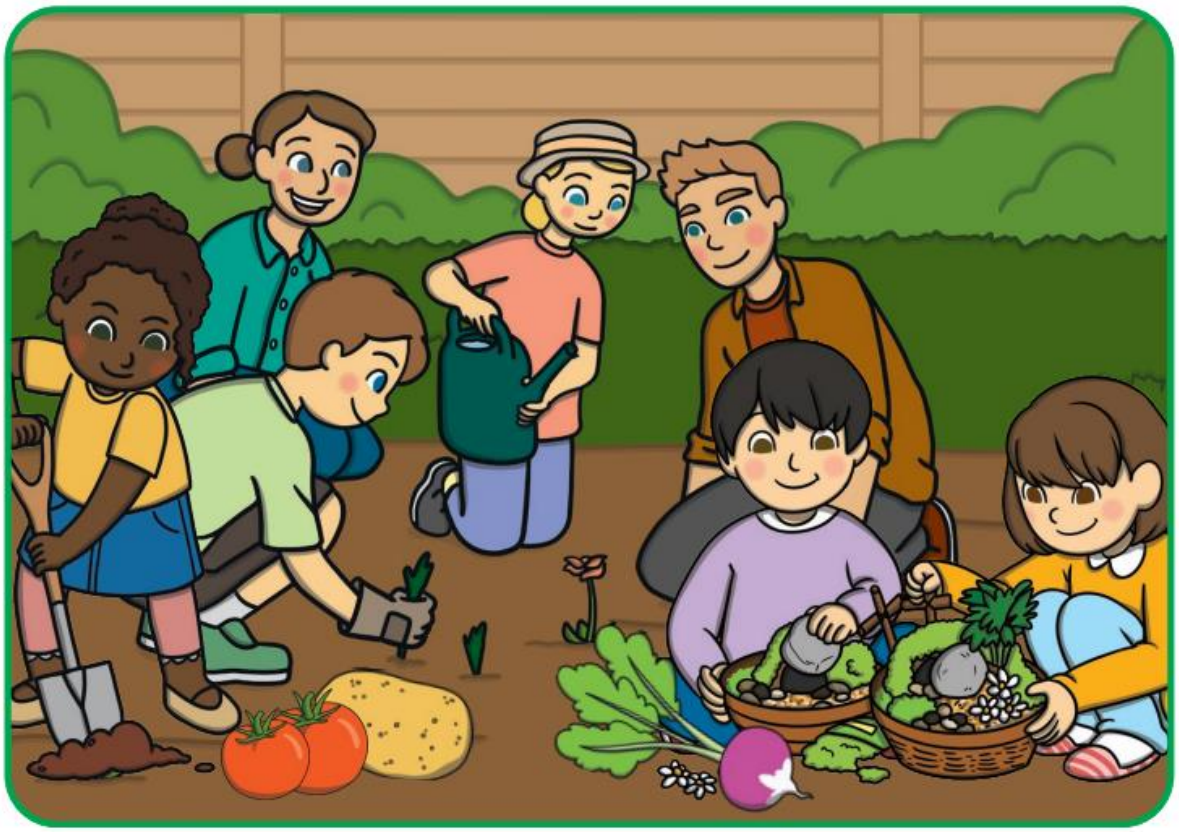

Example: The girl is digging.

_____

_____

_____

Sheet 9

What Can You See at the Park?

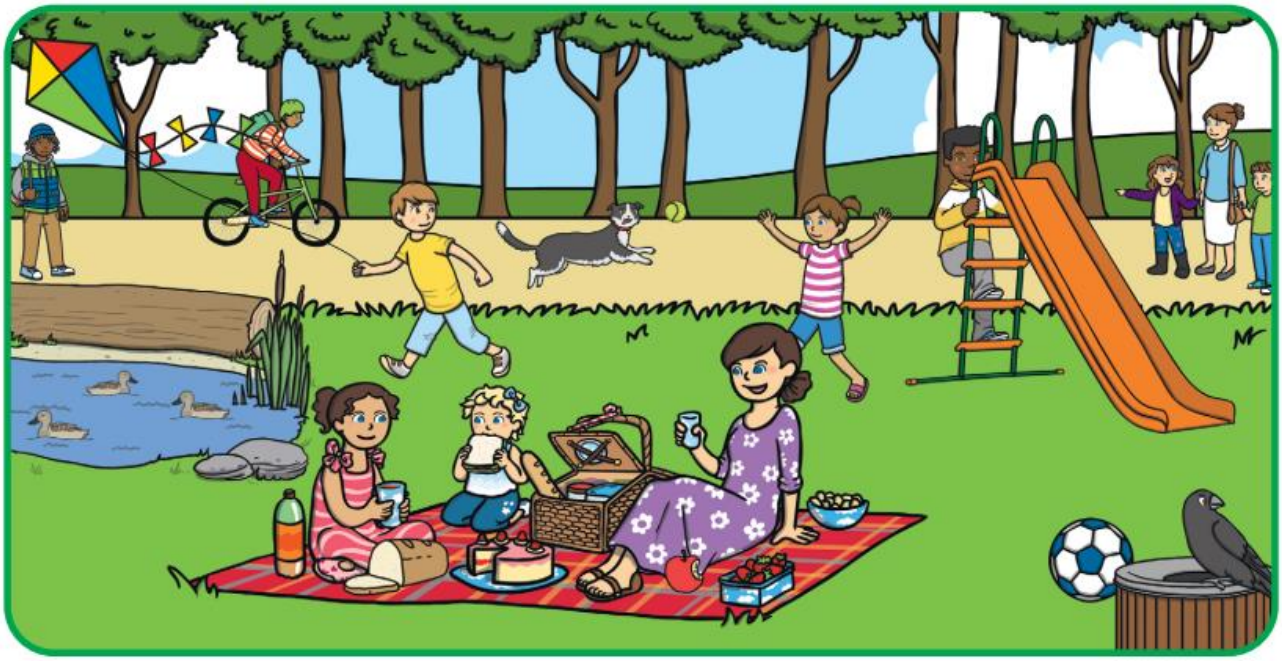

Example: I can see a dog.

_____

_____

_____

Sheet 10

Domino Addition

Use the dominoes to write the addition sentence and answer.

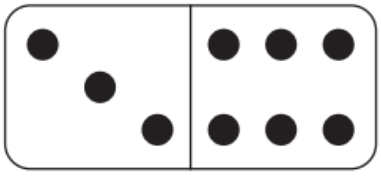

___ + ___ = ___

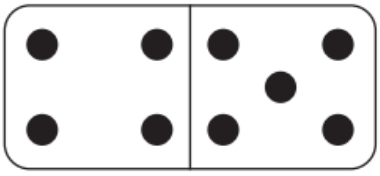

___ + ___ = ___

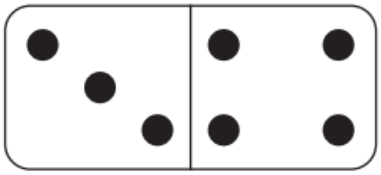

___ + ___ = ___

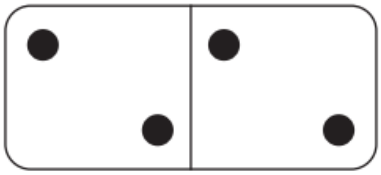

___ + ___ = ___

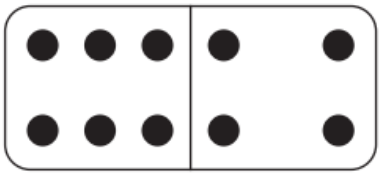

___ + ___ = ___

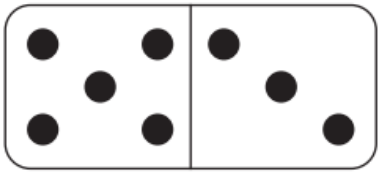

___ + ___ = ___

Sheet 11

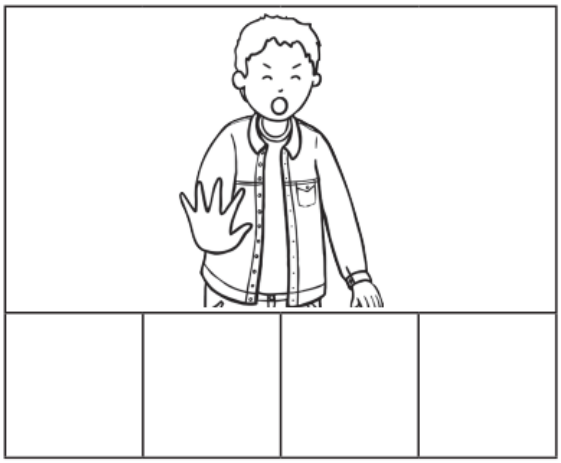

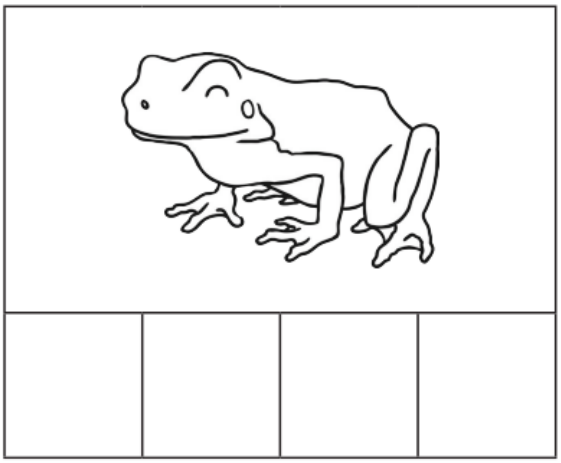

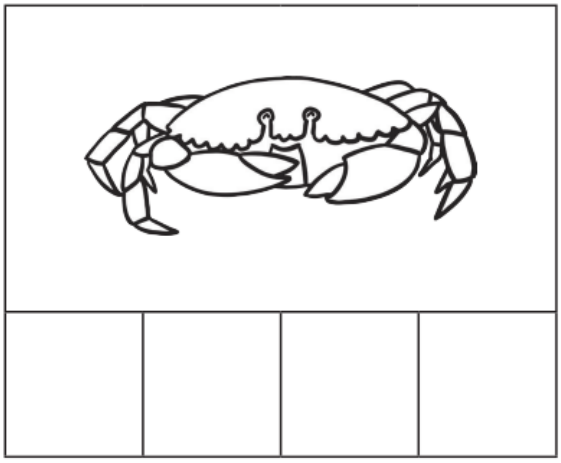

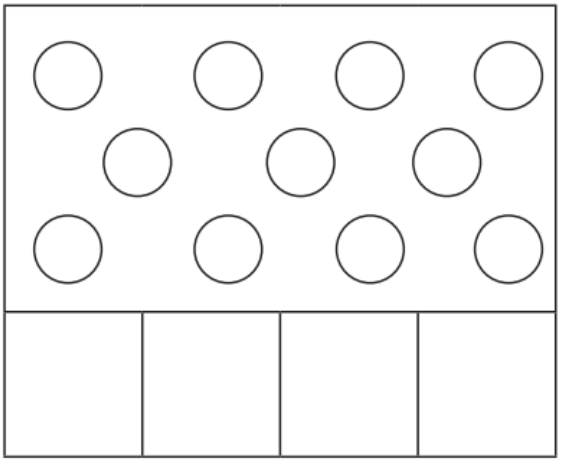

Can you write the word for each picture

Sheet 12

1 + 3 =

4 + 2 =

5 + 5 =

6 + 1 =

2 + 3 =

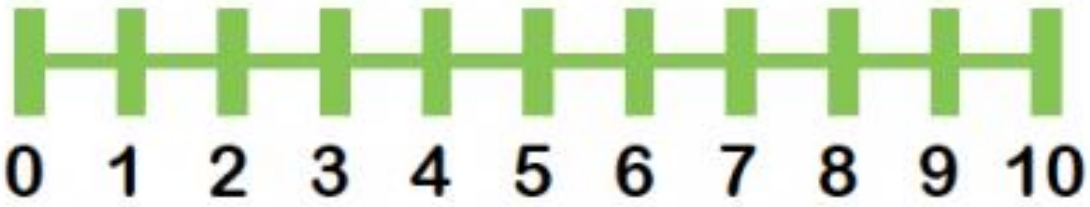

9 + 1 =

Sheet 13

5 – 1 =

3 – 1 =

6 – 3 =

9 – 4 =

7 – 2 =

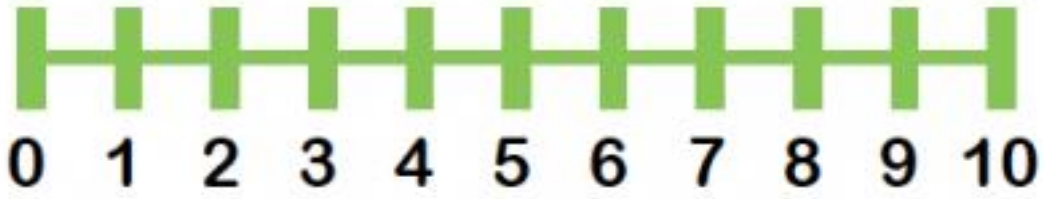

Sheet 14

Can you think of some words with the digraphs –

oo ch sh ai oi th er